



G.D Goenka Public School

Saderbal, Lal Bazar Srinagar, J&K - 190023 - Affiliated to CBSE Vide No.730090
Email: info@gdgoenkasrinagar.com, Ph. No. 9070102020, 9070103030 - www.gdgoenkasrinagar.com



Q1. Write the missing numbers. 50-100

50								
	60							
		70						
			80					
				90				
					100			

Q2. Write the Number Names.

3	
9	
10	
6	
2	
0	
4	
8	
5	
1	

Q3. Complete the skip counting.

2	3			
16	17			
24	25			
33	34			

Q4.Circle the correct number of each word.

Twenty	30, 20, 10
Thirty Four	24, 34 , 44
Forty	40 , 45, 47
Fifty Three	52, 50, 53
Ten	10, 3, 6
Sixty	79, 82, 60
Twenty Two	20, 21, 22
Thirteen	14, 13, 18
Twelve	9, 19, 12

Q5.Match the Number names with numbers.

Six	20
Eight	13
Seventeen	18
Nine	6
Eleven	8
Eighteen	17
Thirteen	9
Twenty	11

Q6.What number comes next

84	
60	
77	
99	
51	
48	
37	
29	





Q7. Write the numbers that comes before.

	57
	22
	10
	83
	79
	64
	30
	11

















Q8. What comes in between

22		24
3		5
16		18
28		30
40		42
76		78
89		91
10		12

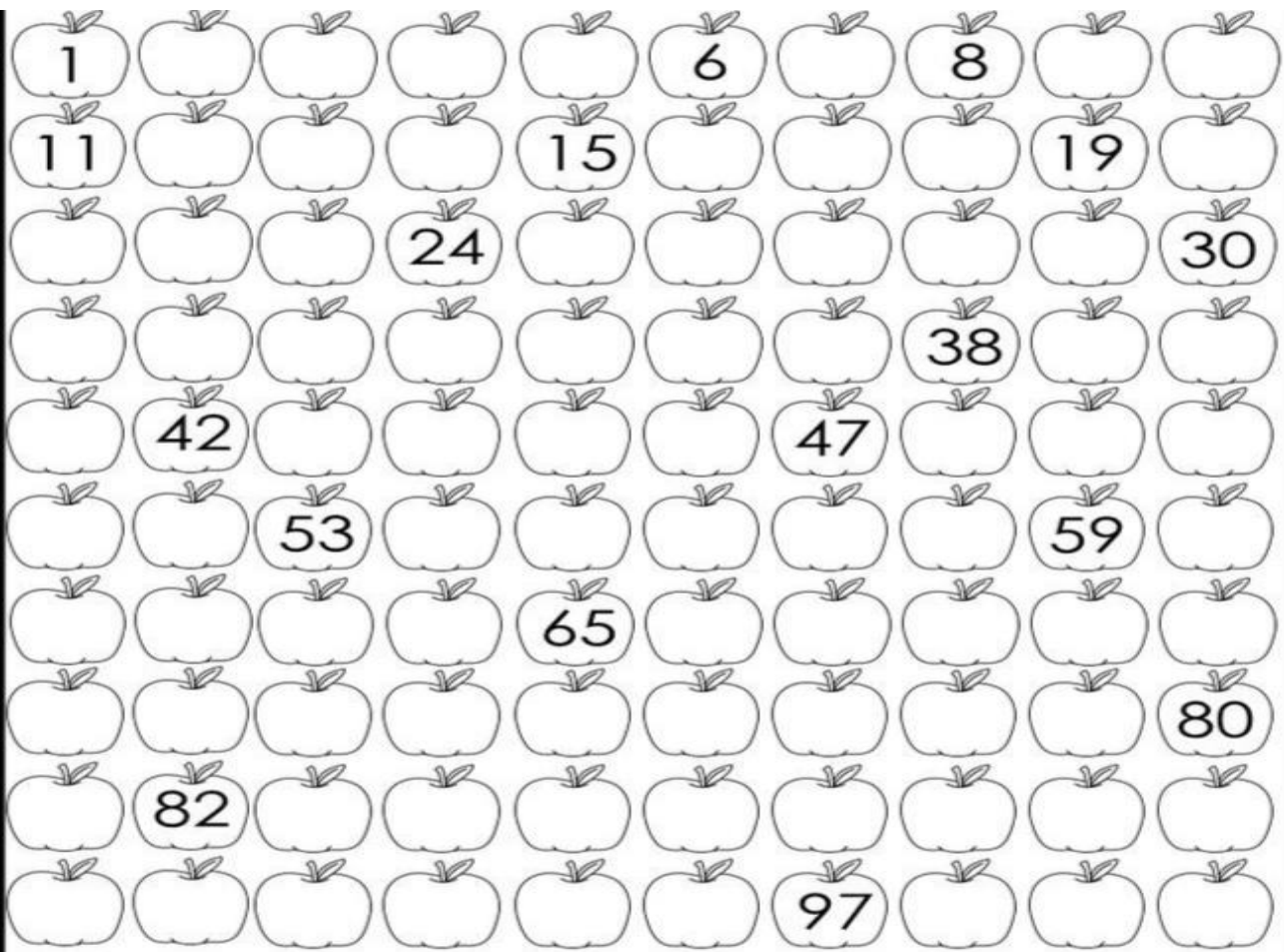
Q9..Circle the correct number of images

	2 3 5
	4 6 7
	2 4 5
	4 6 7

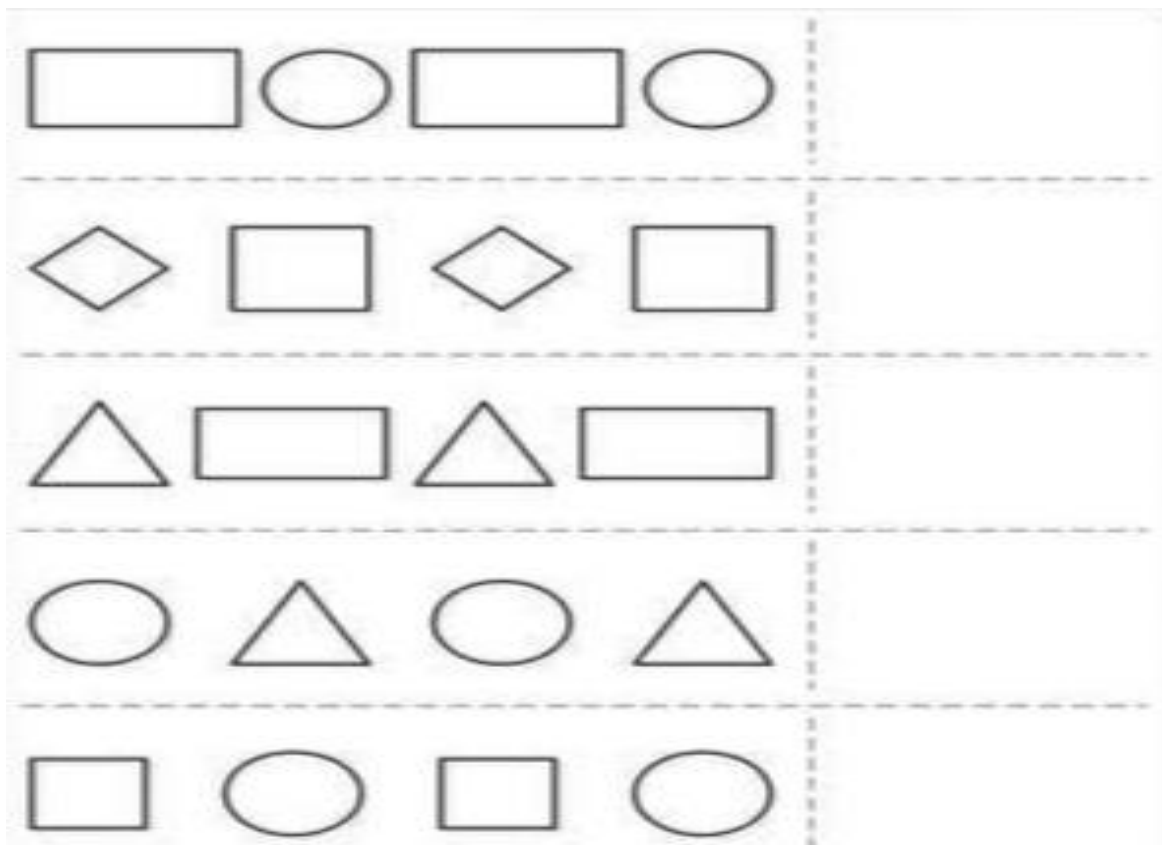
Q10.Use the dice to help you add (+) the numbers.

  $2 + 3 = \underline{\quad}$	  $5 + 1 = \underline{\quad}$
  $4 + 2 = \underline{\quad}$	  $6 + 3 = \underline{\quad}$
  $5 + 5 = \underline{\quad}$	  $3 + 4 = \underline{\quad}$
  $1 + 2 = \underline{\quad}$	  $5 + 6 = \underline{\quad}$











Q11. Write the missing numbers to count the apples.



Q12. Draw the shape that comes next




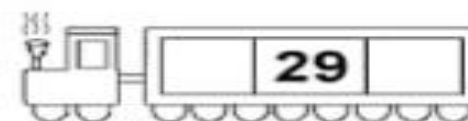
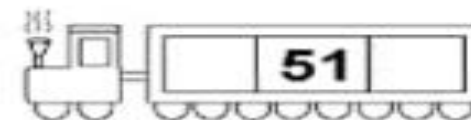
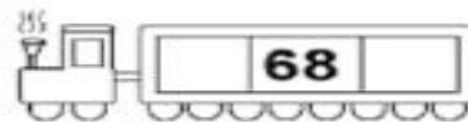
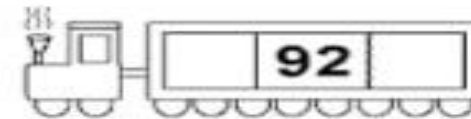
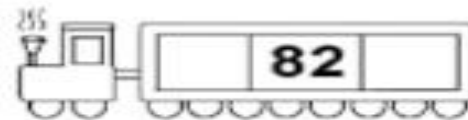
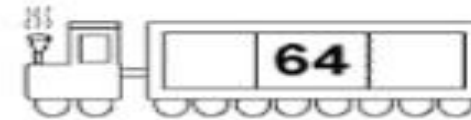
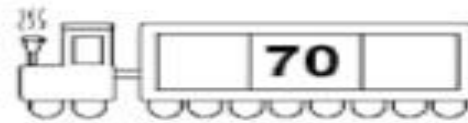


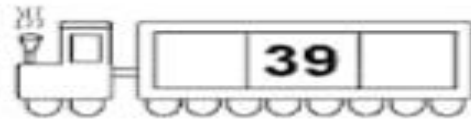
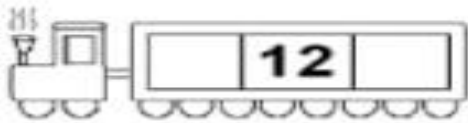

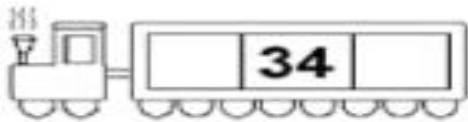
Q13.Count the objects and write number and its number name.

Objects	Number	Number Name
		
		
		
		
		
		
		
		
		
		

Q14.See the pattern below . Can u tell what comes last?



Q15. Write the numbers that comes before and after.



Q16. Count the objects to complete each addition problem.



Q17. Write the correct symbol in the boxes. The first one is done for you.

(greater than >) (less than <) (equal to =)

4 < 6

9 3

5 4

2 2

7 8

3 5

23 18

12 12

76 69

45 55

9 90

16 8

64 52

37 37

89 91

27 29

42 40

65 68

71 23

32 33

39 40

53 35

13 14

11 11


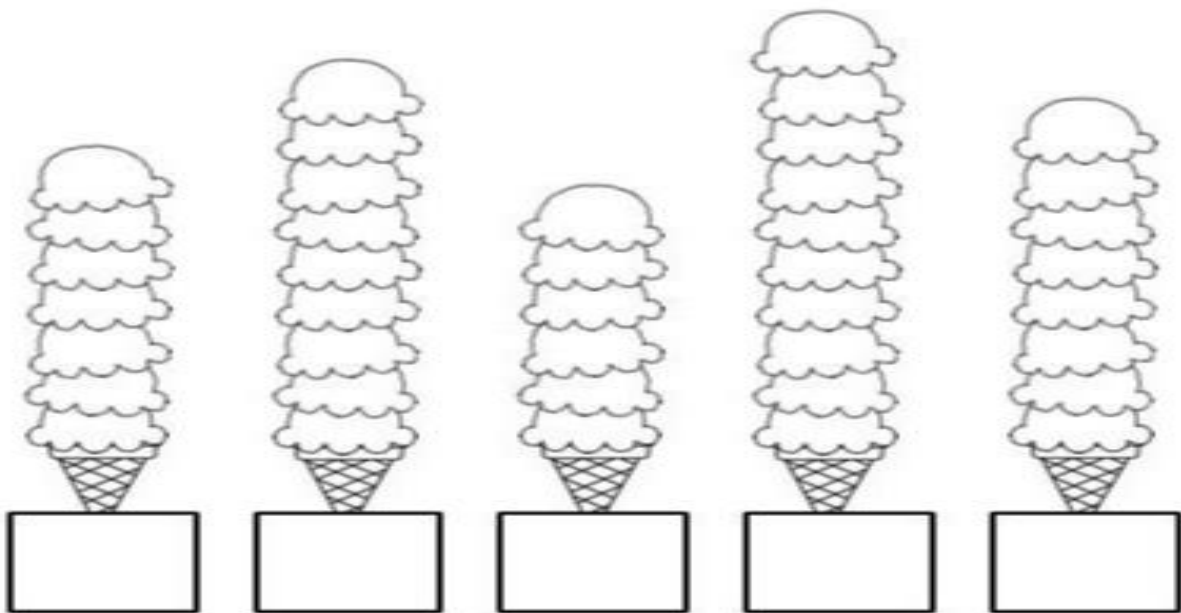
82 92

29 26










72 69

Q18. How many scoops?






Count, Cut and paste the numbers.



Q19.Count and Colour the flowers . Fill in the correct circle.

 (2) (3) (1)	 (5) (7) (6)	 (4) (3) (5)
 (3) (5) (4)	 (9) (7) (8)	 (1) (2) (3)
 (7) (5) (6)	 (3) (2) (1)	 (8) (10) (9)

Q20.Can u help Newton to fill in the missing numbers by counting back in ones.

13	12	11		9		7	6	
12		10	9	8		6		
15	14		12		10		8	
14	13		11	10		8		
11		9		7		5	4	
13		11	10		8		6	