G.D GOENKA PUBLIC SCHOOL

Subject: Math

Date:-13-11 -2021

Let's revise

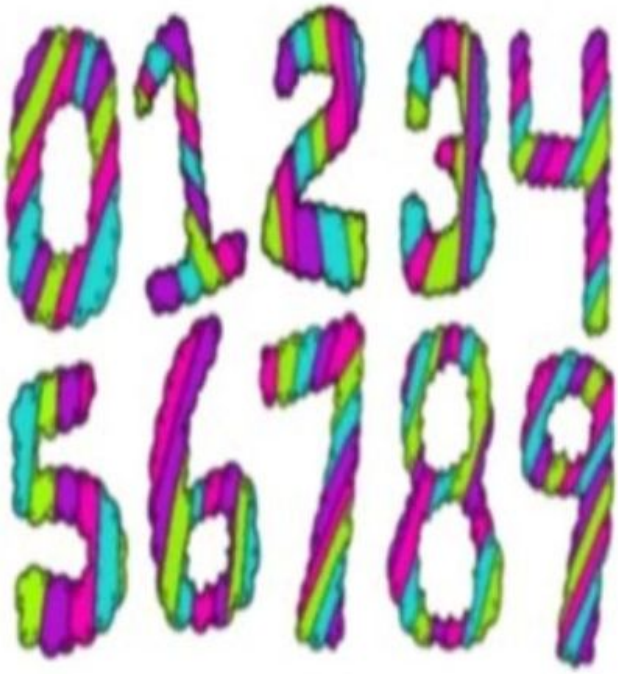

Count the objects and encircle the correct number:

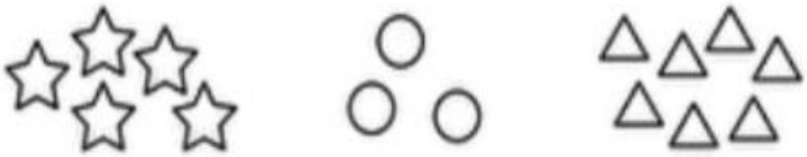

4 5 7 1 2 3 4 7 9

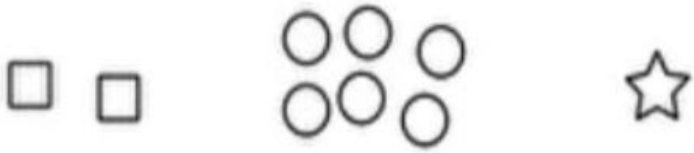

2 4 6 6 7 8 0 1 9

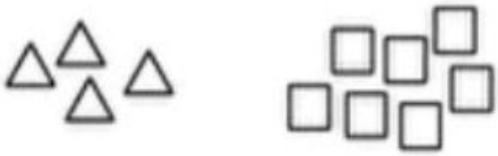

3 4 5 7 8 9 0 9 2

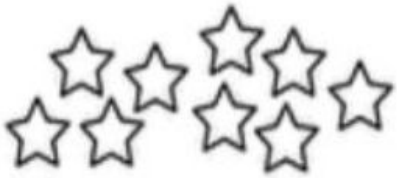

7 8 9 1 4 0

Thankyou...