G.D GOENKA PUBLIC SCHOOL

Subject: Math

Date:20-09 -2021

Topic: Numbers

Recapitulation of numbers

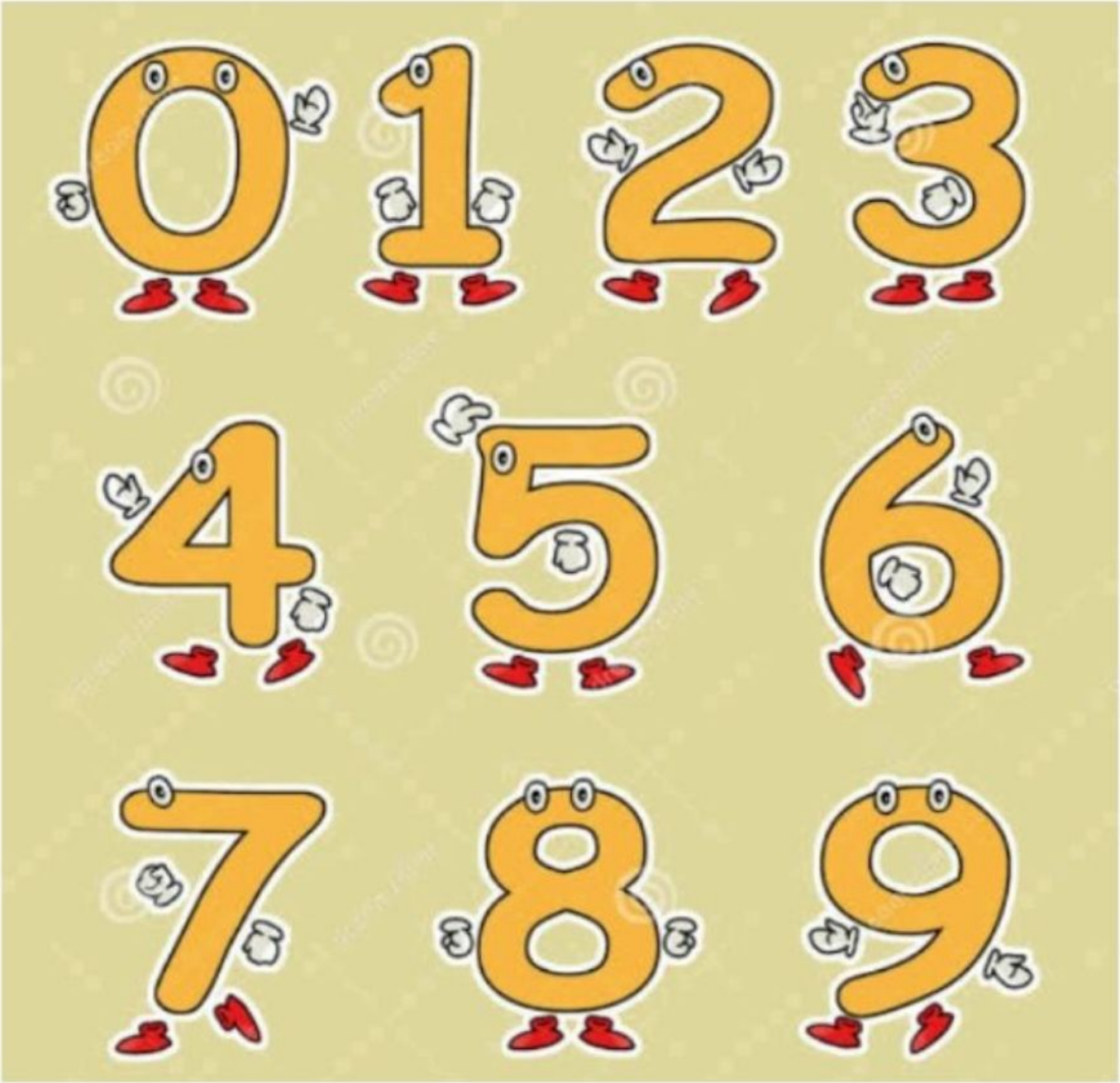

Encircle the set of dots that match with the number.

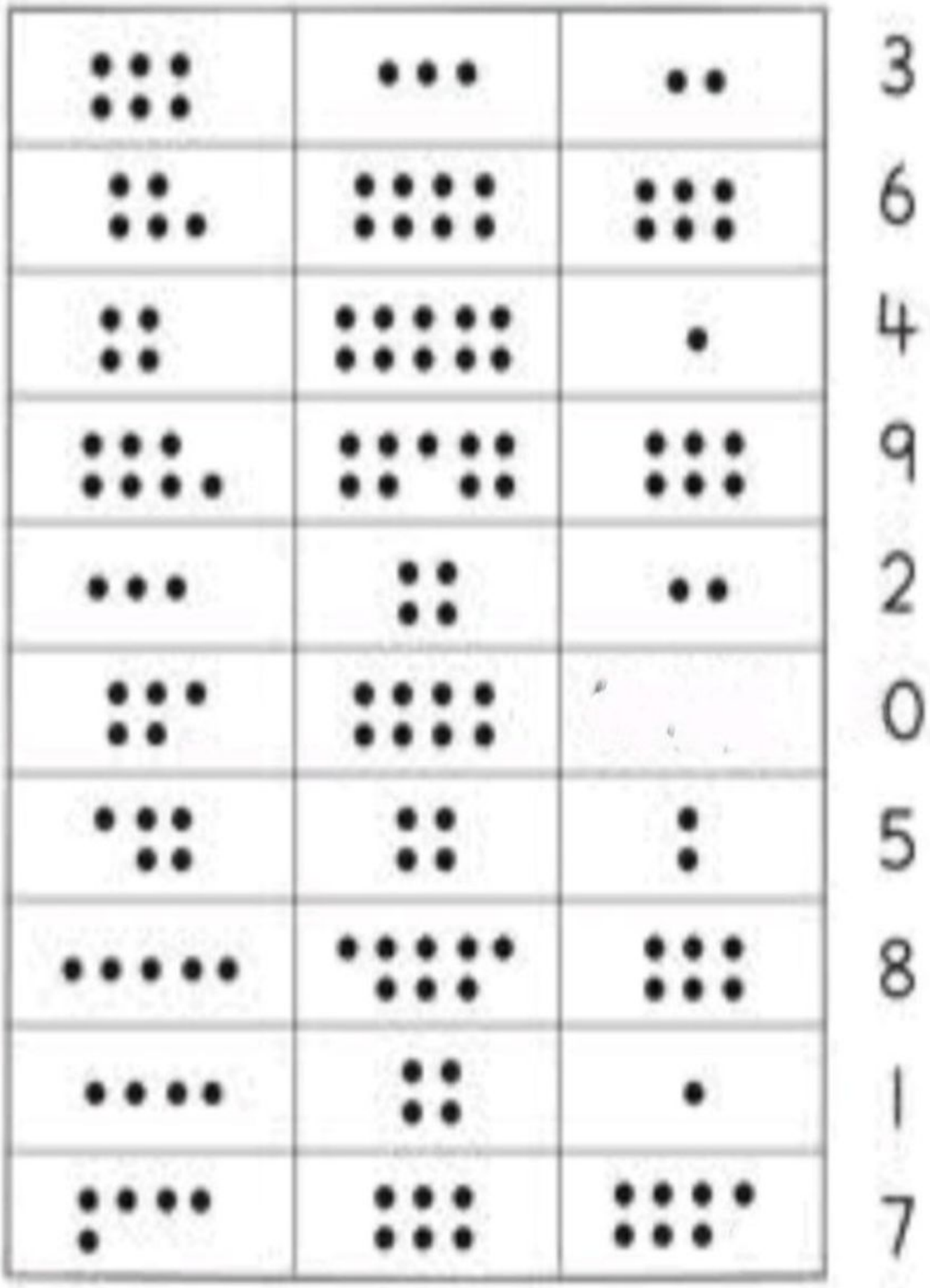

Do page no. 47 of your maths notebook.

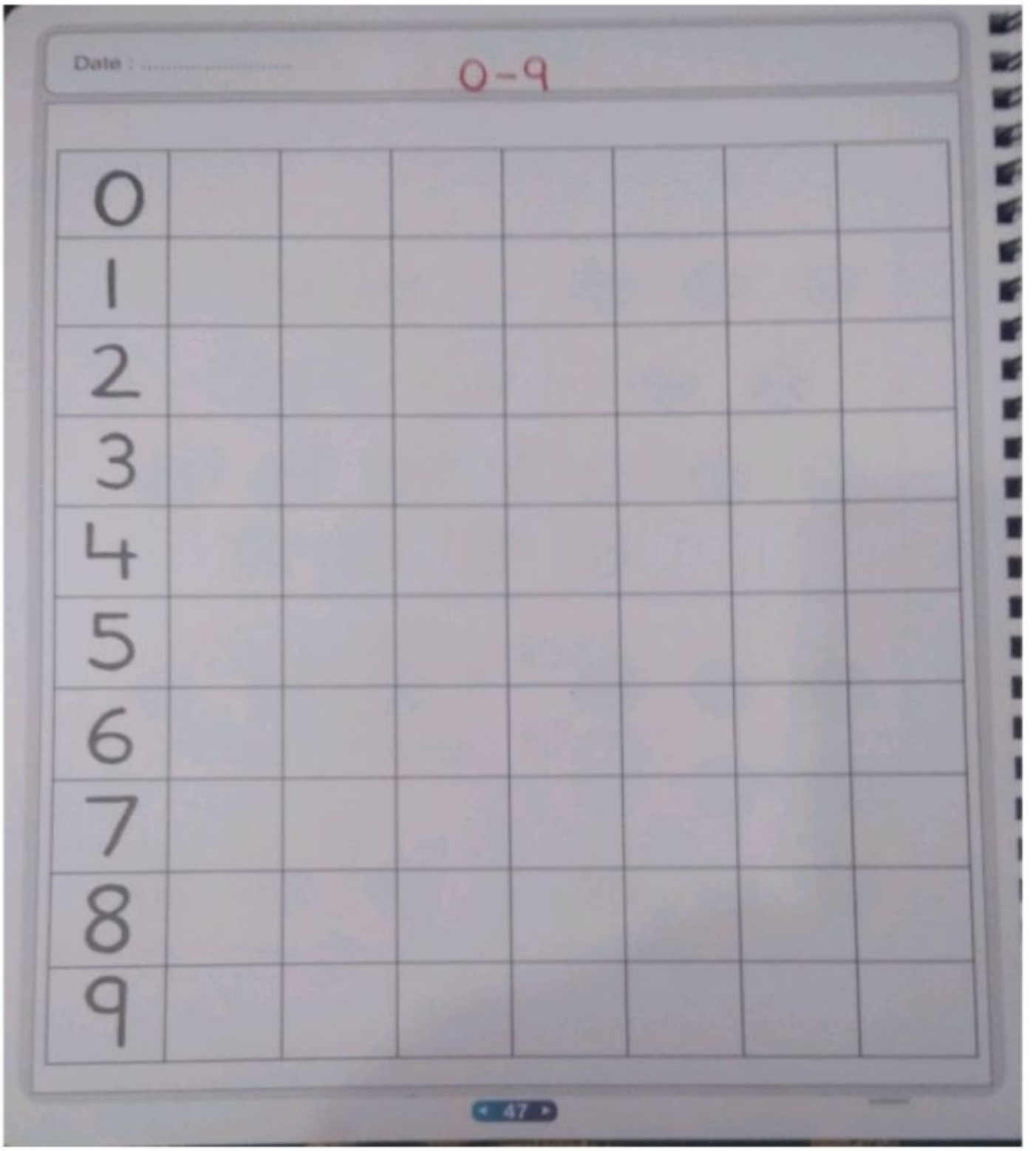

Date : .....

0-9

0							
1							
2							
3							
4							
5							
6							
7							
8							
9							

47

Thankyou....